ES

1 2

Count the number of objects in each group.

a) 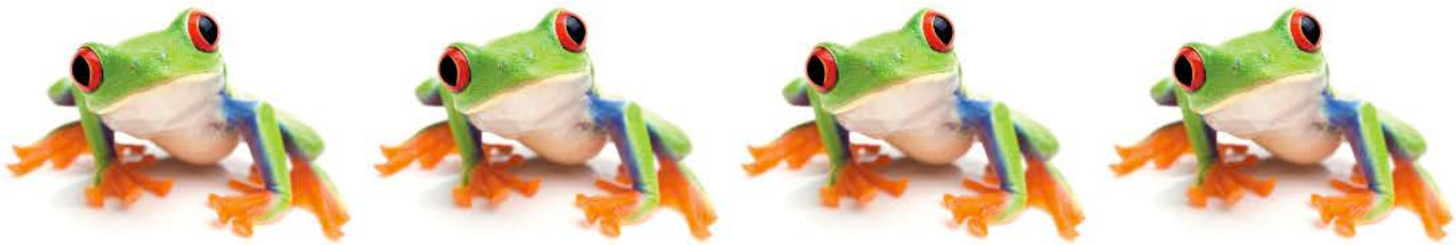 = ☐

b) 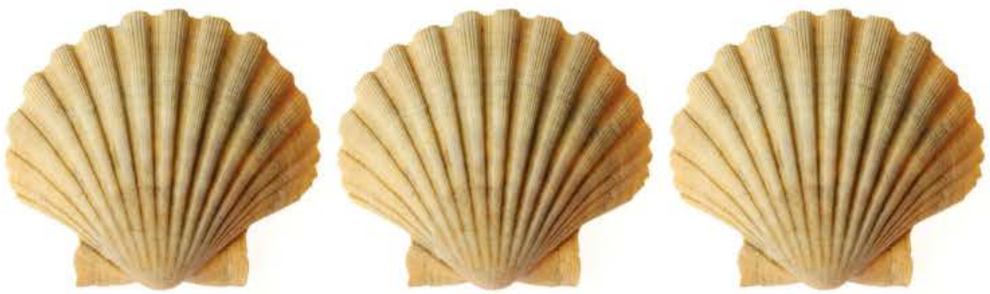 = ☐

c) 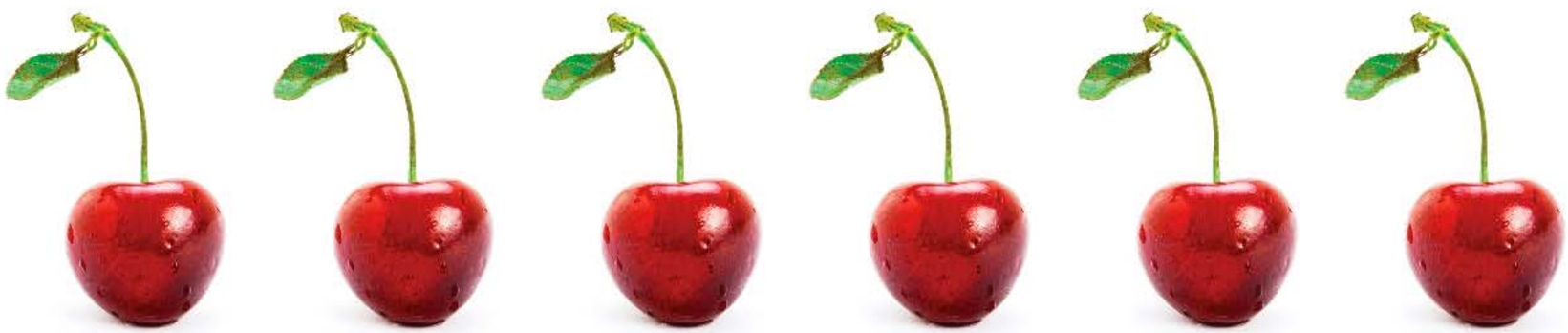 = ☐

1 2 3 4 5 6 7 8 9 0

Reset

ES

1 2

Whole numbers can be odd or even. **Odd numbers** end with the numbers 1, 3, 5, 7 or 9. **Even numbers** end with the numbers 2, 4, 6, 8 or 0.

Touch the even numbers below.

6 12 3 15 10 17 9 8

Reset

ES

1 2 3

How many objects are shown in the following groups?

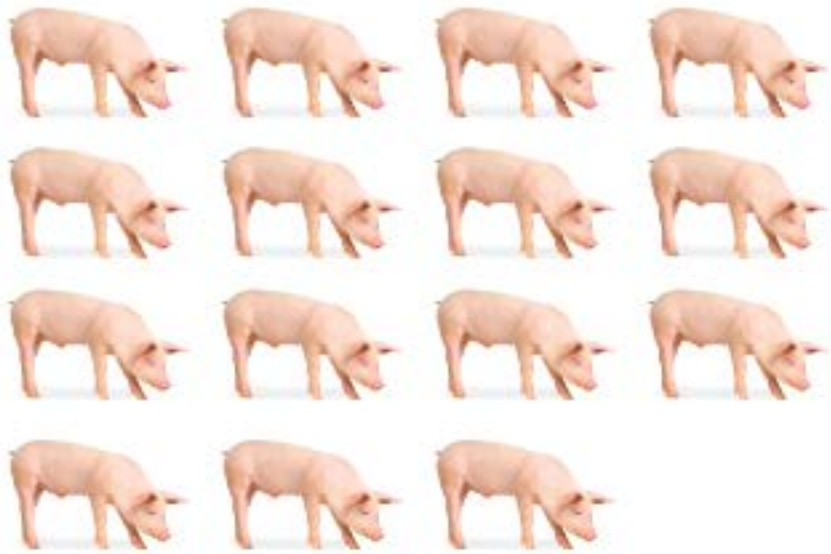

1/6

1 2 3 4 5 6 7 8 9 0

Reset