ES

1 2 3

What sign (+ or -) is missing to make the following sentences true?

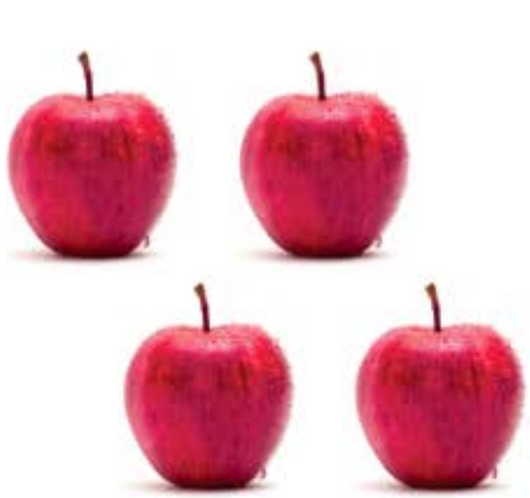

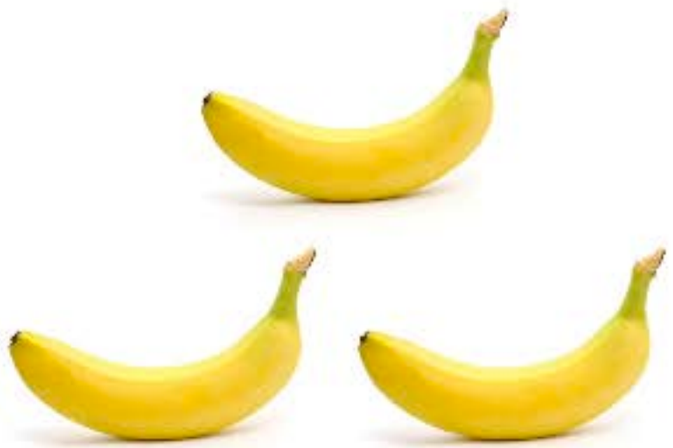

= 7

1/6

+

-

Reset

ES

1 2 3

What sign (+ or -) is missing to make the following sentences true?

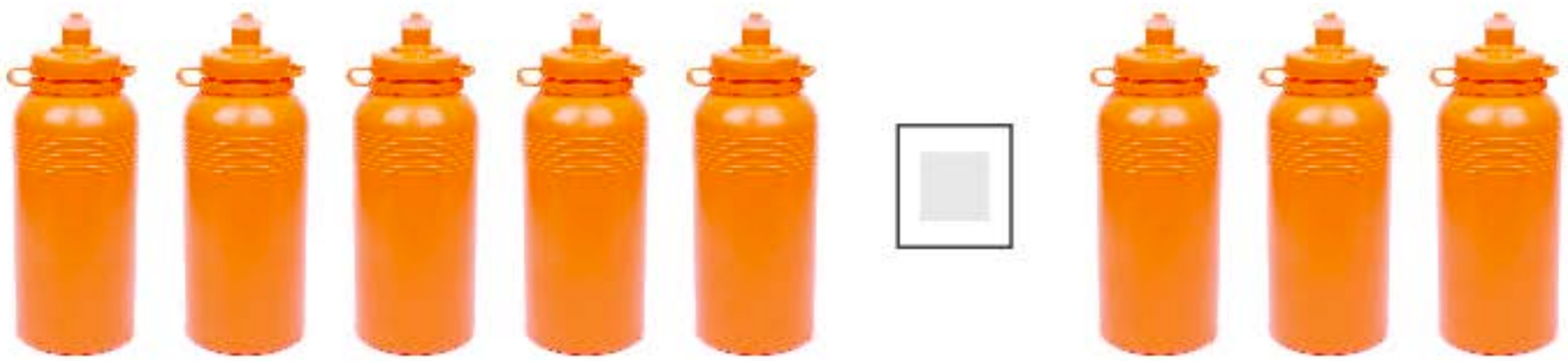

= 8

3/6

+ -

Reset

ES

1 2 3

What sign (+ or -) is missing to make the following sentences true?

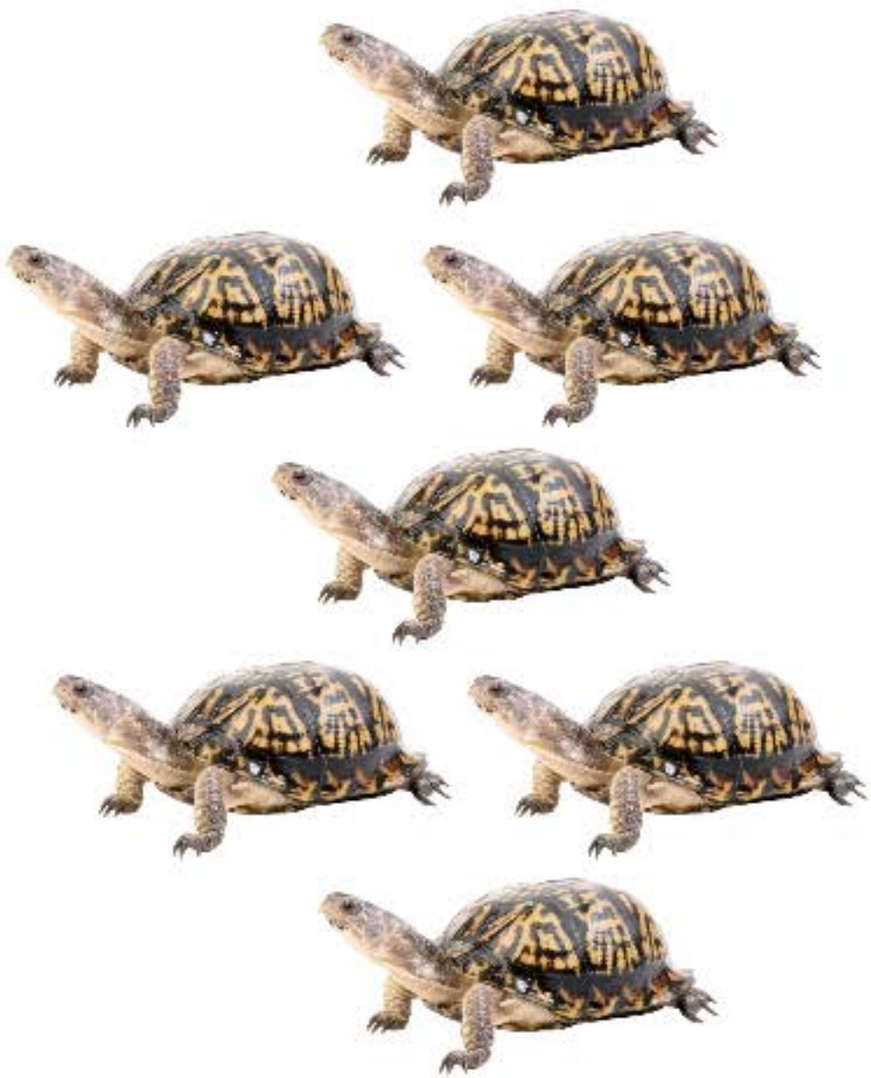

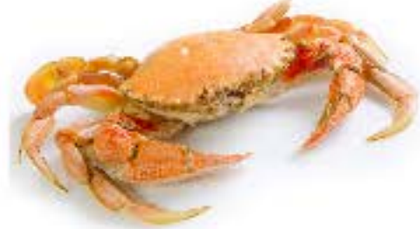

= 6

6/6

+ -

Reset