ES

1 2

Are the following pairs of shapes similar or congruent?

a)

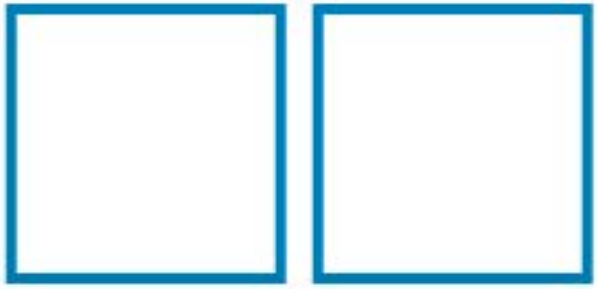

SIMILAR

CONGRUENT

b)

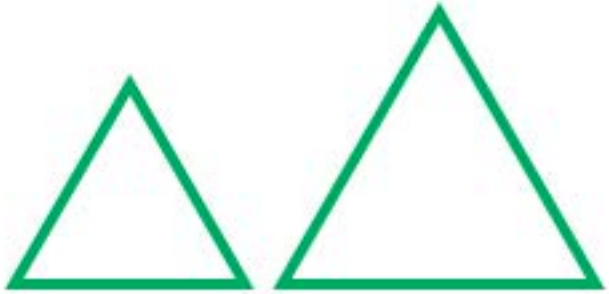

SIMILAR

CONGRUENT

c)

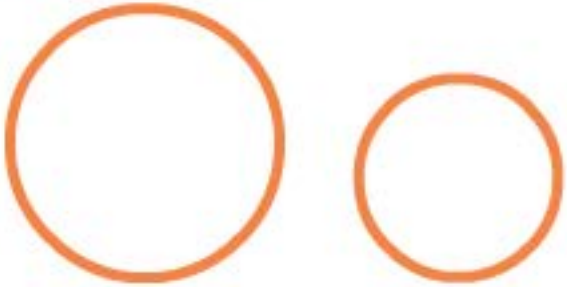

SIMILAR

CONGRUENT

Reset

ES

1 2

Use the provided shapes to create the following shapes.

a)

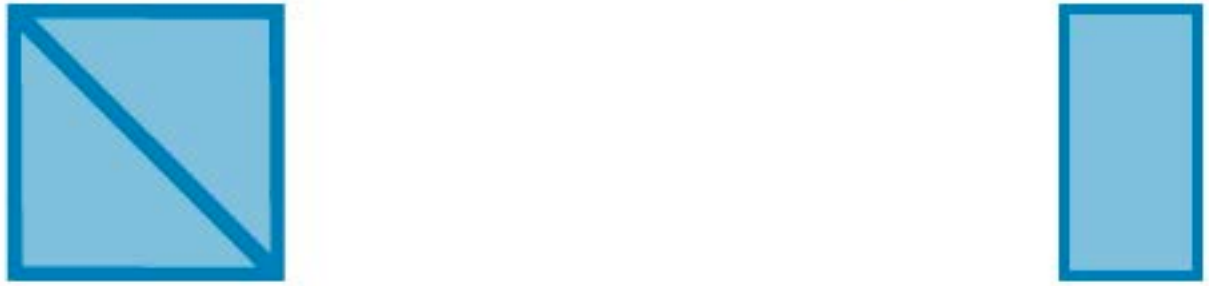

b)

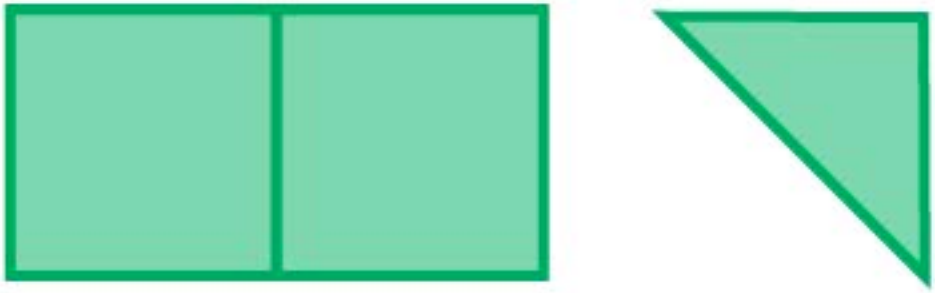

c)

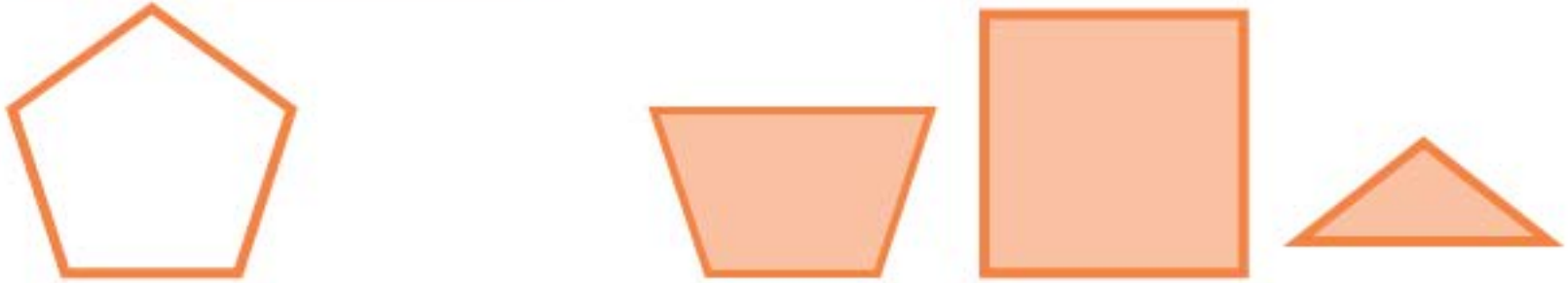

Reset

ES

1 2

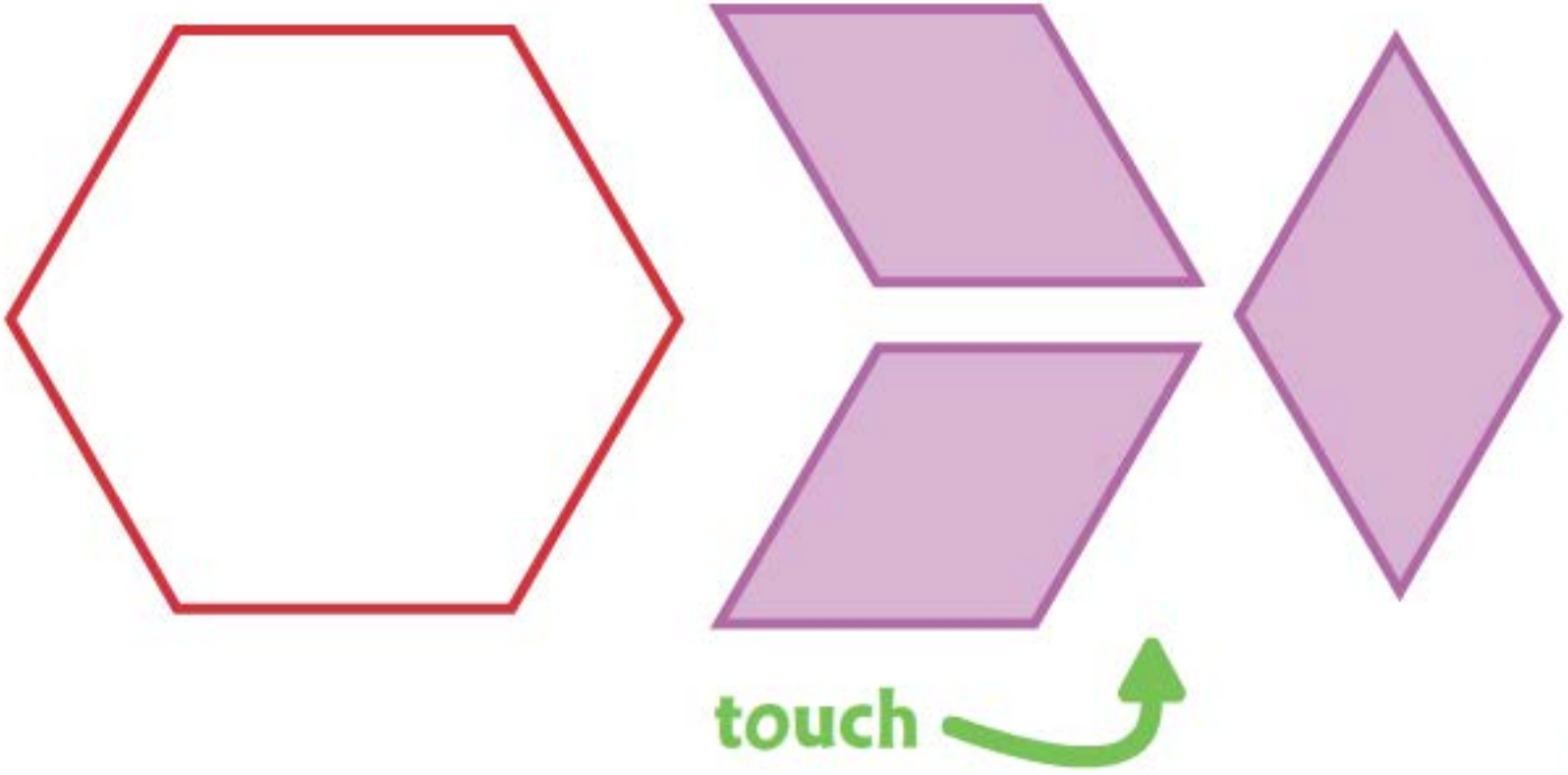

Different shapes can be used to make other different shapes. Below is an outline of a hexagon and several different shapes. Touch the shapes to combine them to make a hexagon.

Reset