ES

1 2 3

Which 2-D shapes were used to make the following 3-D shapes?

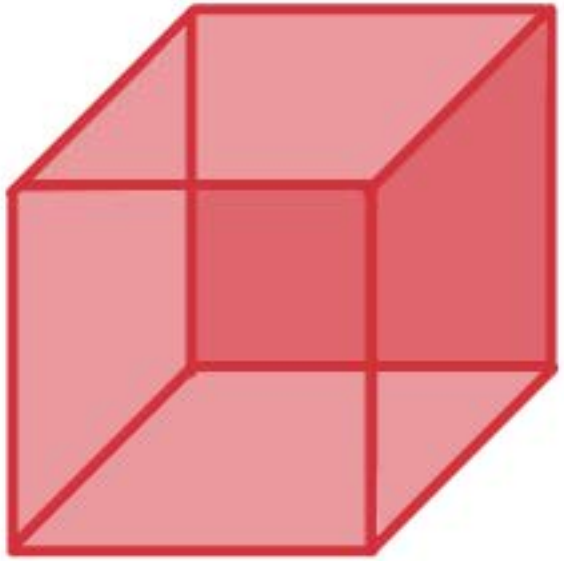

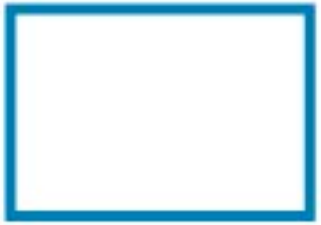

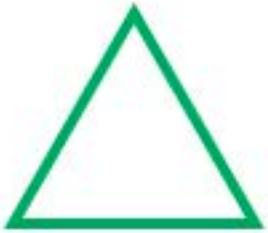

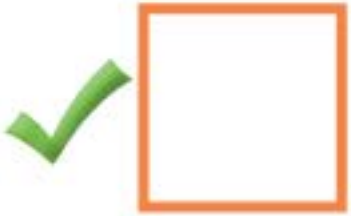

1/6

Reset

ES

1 2 3

Which 2-D shapes were used to make the following 3-D shapes?

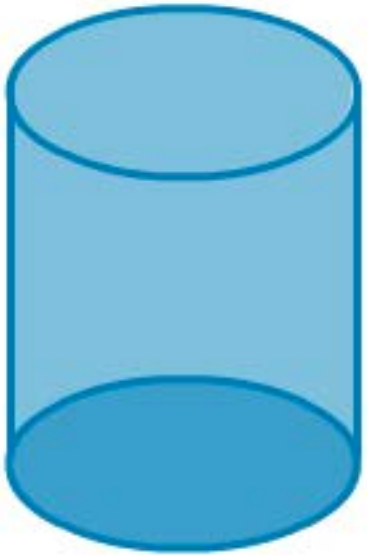

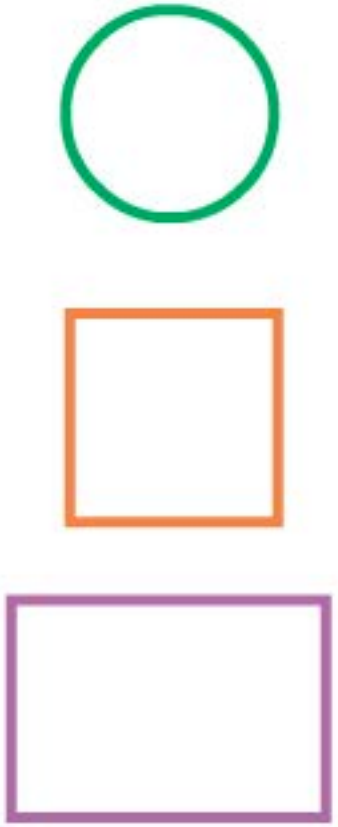

Reset

ES

1 2 3

Which 2-D shapes were used to make the following 3-D shapes?

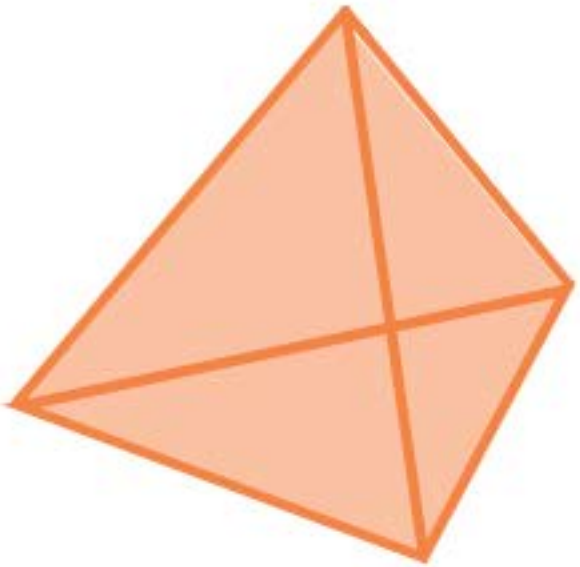

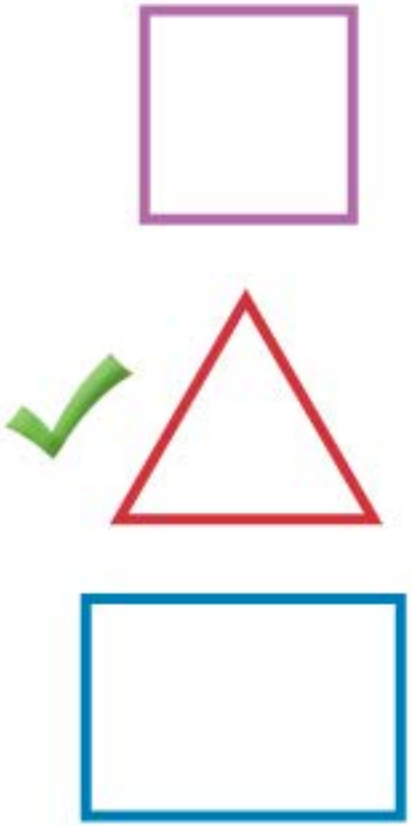

5/6

Reset