ES

1 2 3

Find the area for the following shapes.

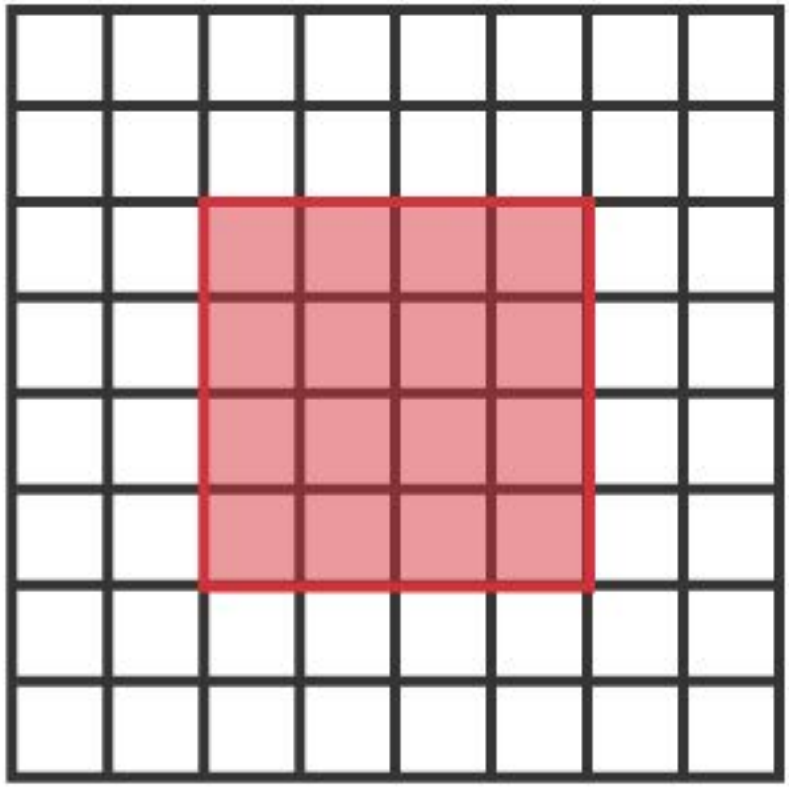

square units

1/6

1 2 3 4 5 6 7 8 9 0

Reset

ES

1 2 3

Find the area for the following shapes.

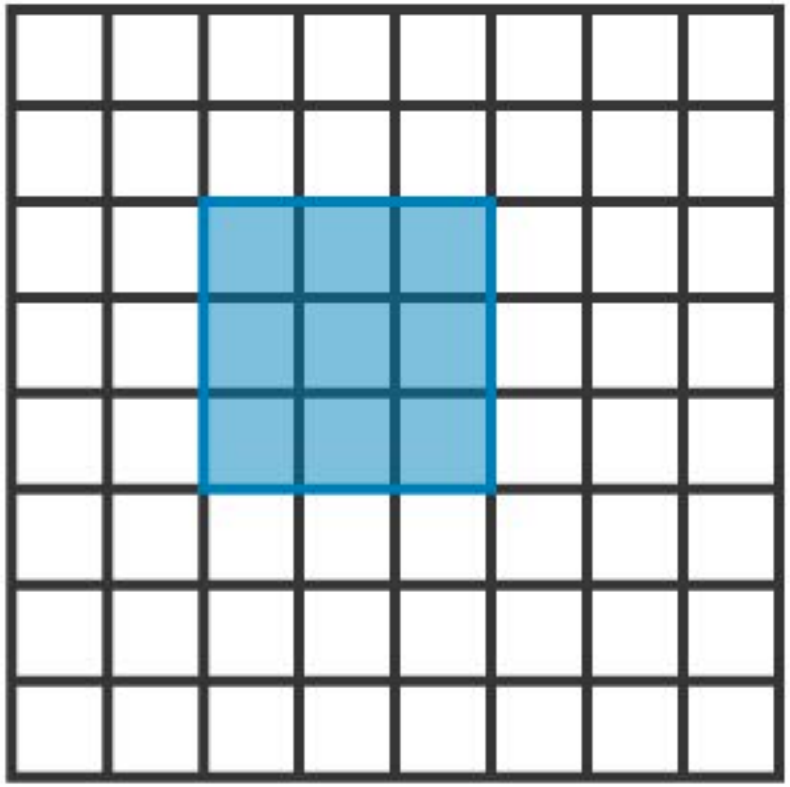

9

square units

3/6

1 2 3 4 5 6 7 8 9 0

Reset

ES

1 2 3

Find the area for the following shapes.

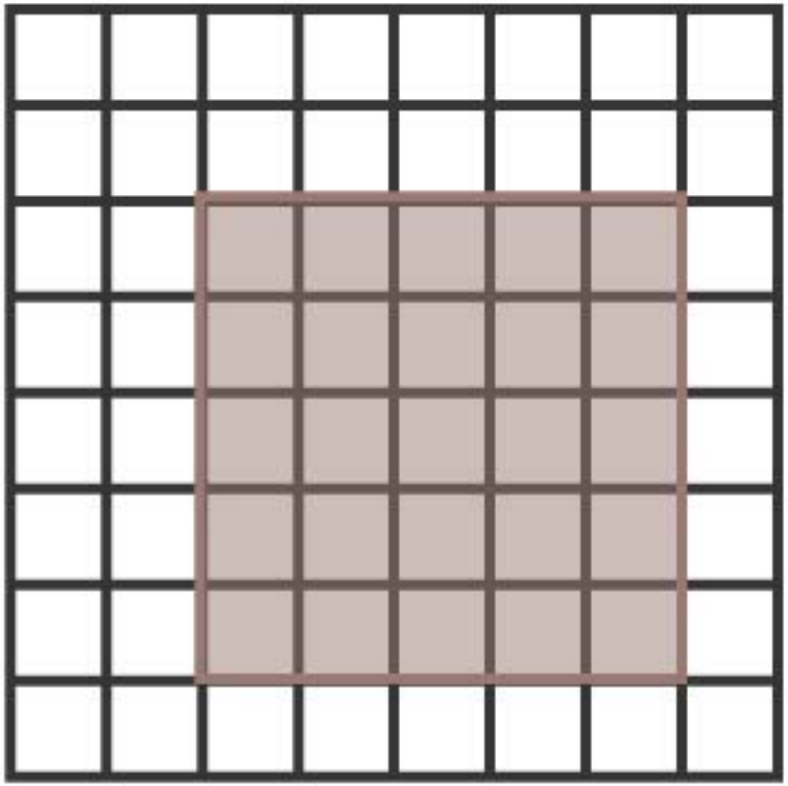

25

square units

6/6

1 2 3 4 5 6 7 8 9 0

Reset