ES

1 2

Touch the objects that have a larger area in each pair.

a)

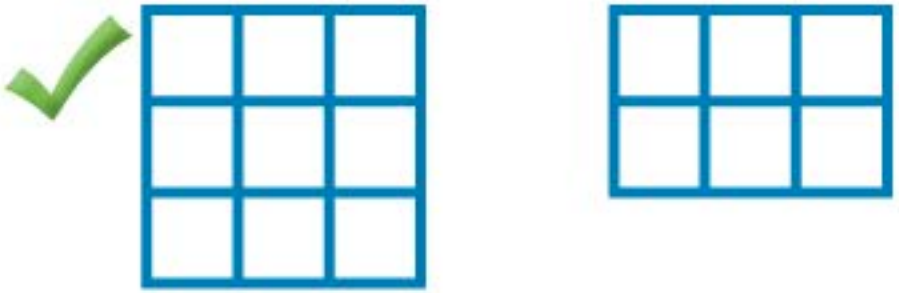

b)

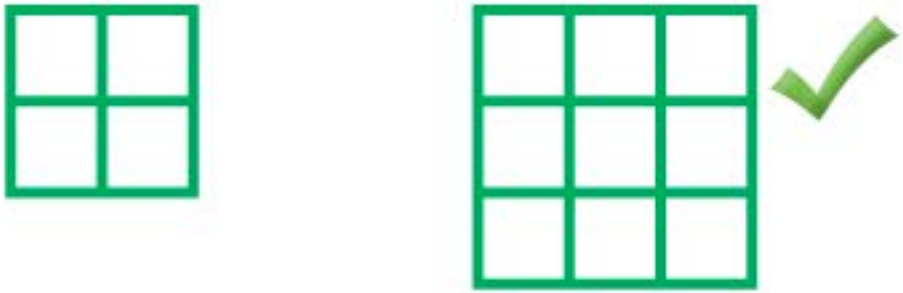

c)

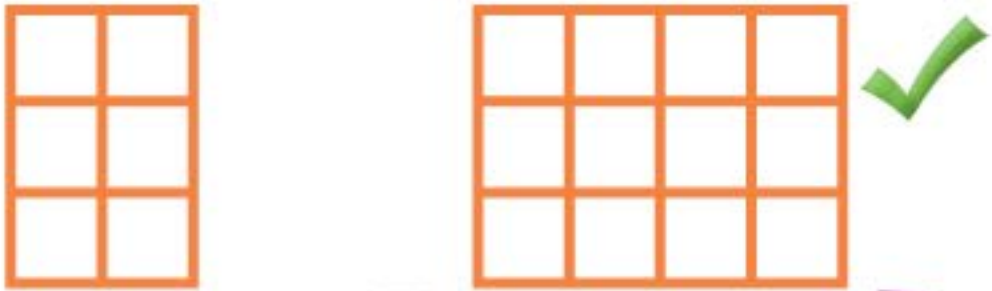

WELL DONE!

Reset

ES

1 2

Touch the largest volume measurement in the following pairs.

a) 5 milliliters 5 liters

b) 5 cups 1 quart

c) 4 quarts 2 gallons

Reset

ES

1 2

Area is the amount of space objects take up. This helps people learn the size of an object. Below are two shapes. Use the ruler tool to measure the length of each side of both shapes. Then, touch the shapes to reveal their lengths.

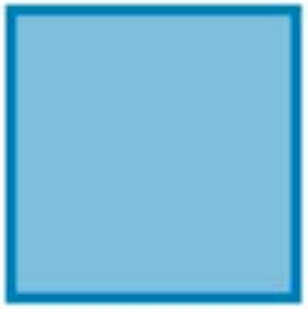

2 in (5 cm)

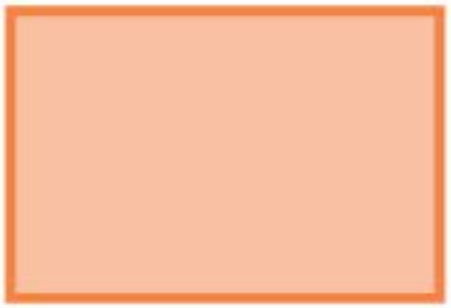

2 in (5 cm)

3 in (7.6 cm)

(continue)

Reset