ES

1 2

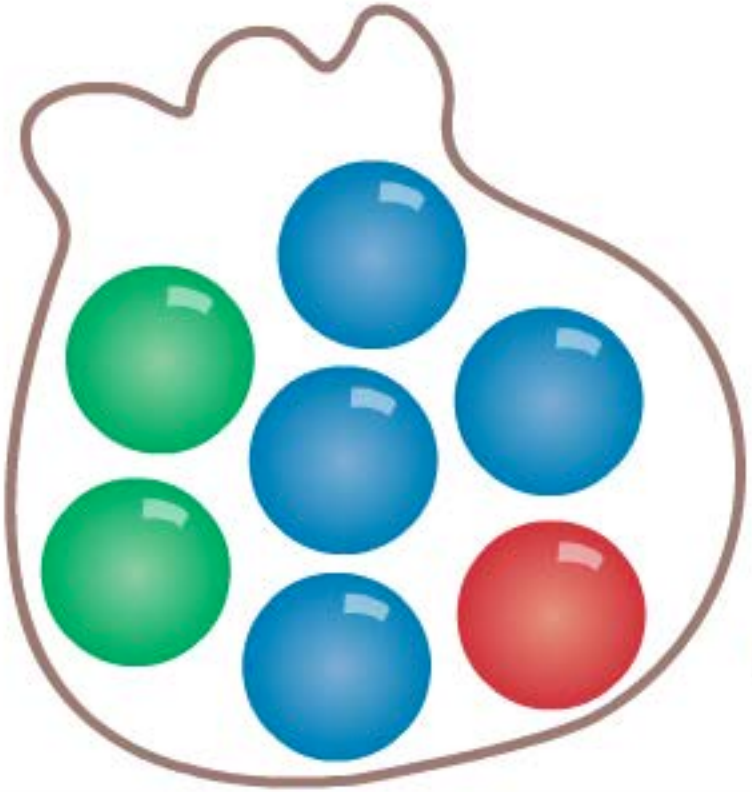

Let's practice! Look at the marbles below. Pretend these marbles are placed in a bag. If you were to pick one marble out of the bag, are you **LIKELY** or **LESS LIKELY** to choose blue?

There are 7 total marbles.

touch

Reset

ES

1 2 3 4 5 6 7 8

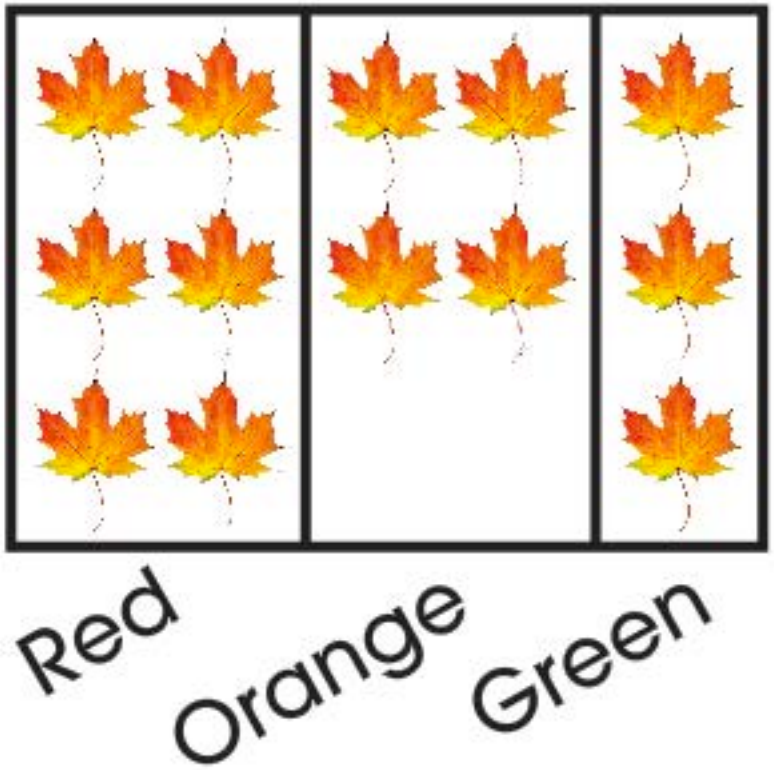

The table to the right shows the different colored leaves Julia collected. How many more leaves are red than orange?

☐ **more leaves are red**

Touch for Solution

1 2 3 4 5 6 7 8 9 0

Reset

ES

1 2 3

A marble collection is shown below. Answer the following questions.

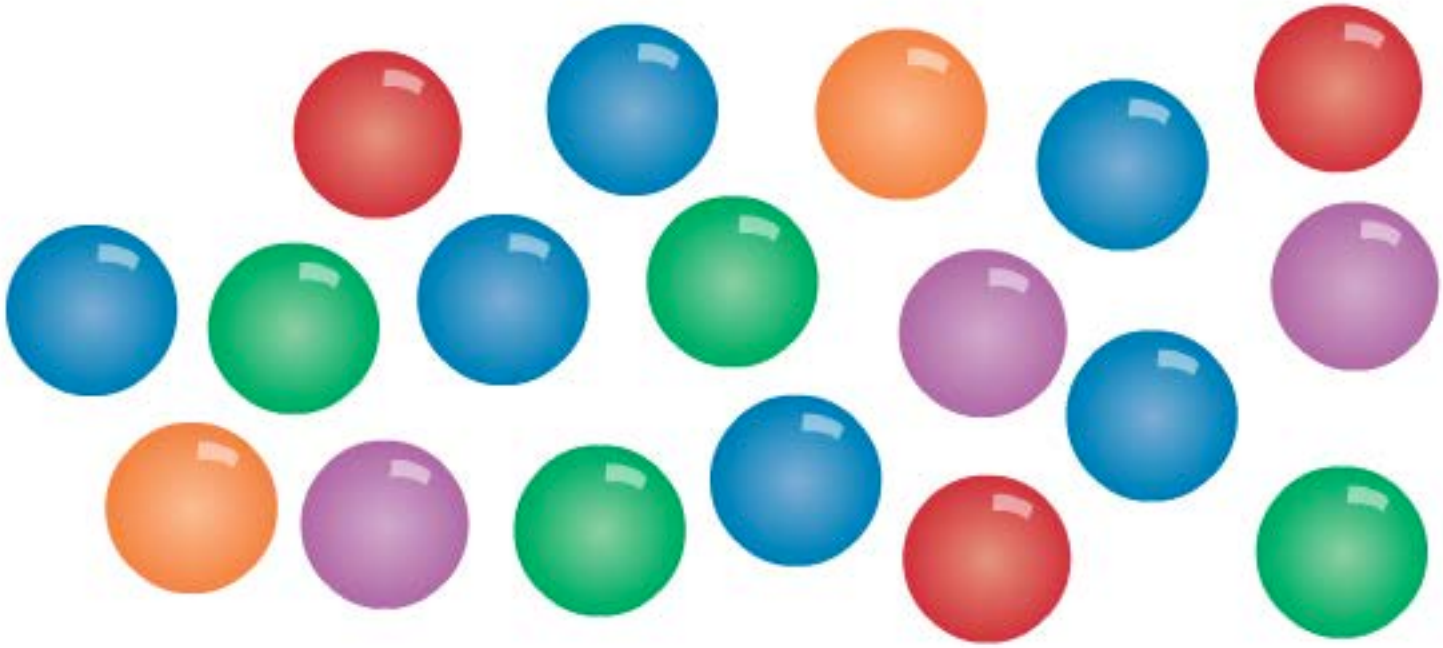

1/6

How many marbles are blue?

6

1 2 3 4 5 6 7 8 9 0

Reset