ES

1 2

Look at the bar graph, then answer the following questions.

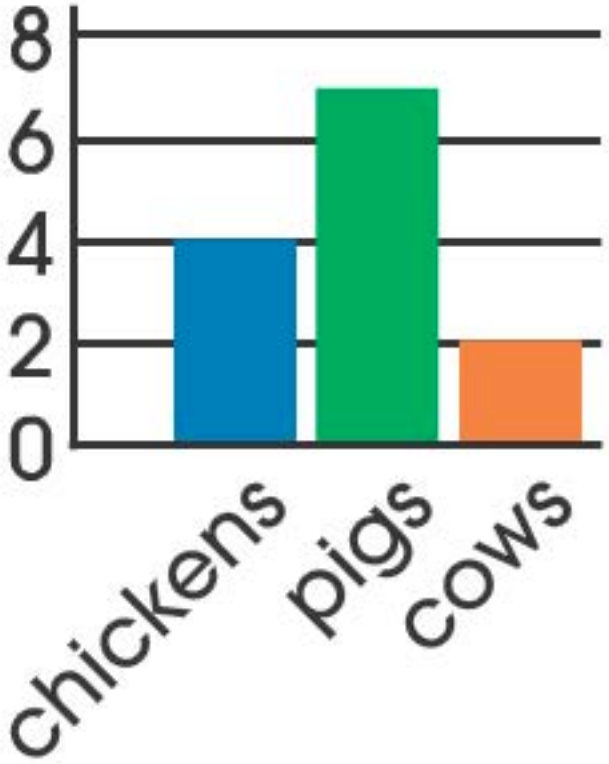

a) How many chickens are on the farm? 4

b) How many cows are on the farm?

c) How many pigs are on the farm?

1 2 3 4 5 6 7 8 9 0

Reset

ES

1 2

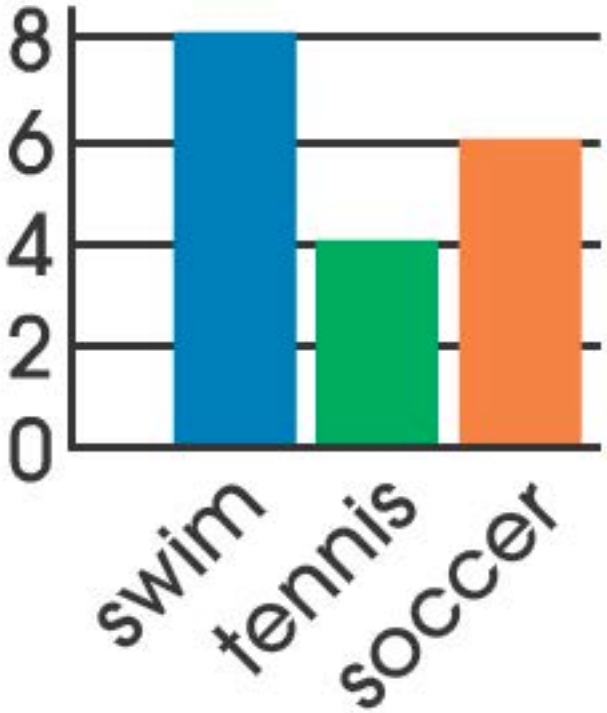

Look at the bar graph, then answer the following questions.

a) How many children swim?

b) How many children play tennis?

c) How many children play soccer?

1 2 3 4 5 6 7 8 9 0

Reset

ES

1 2

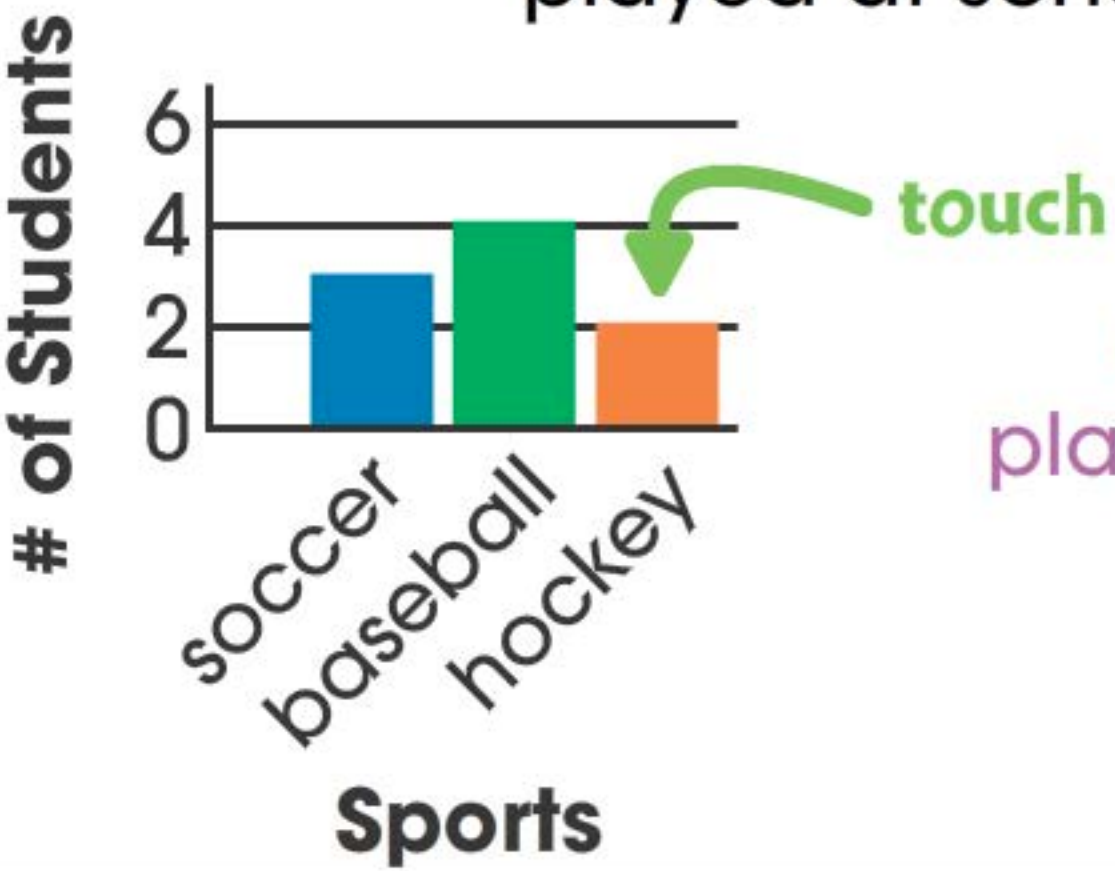

Bar Graphs are used to describe, sort and compare data that has been collected. For example, the bar graph below shows the number of different sports played at school.

4 students played baseball

Reset