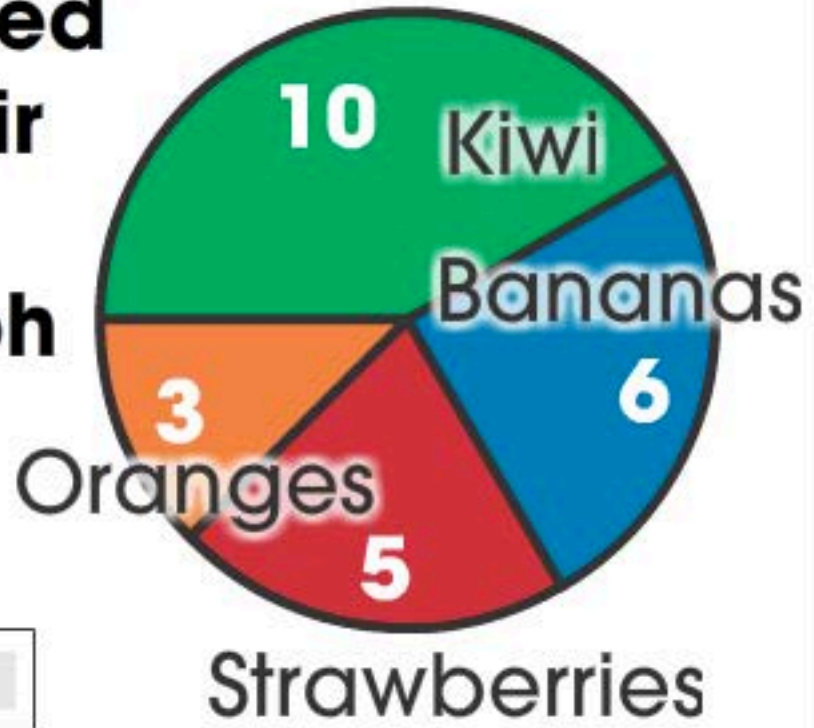




The students of Mr. Gomez's class were asked which type of fruit is their favorite. The results are shown in the circle graph to the right. How many fruits were eaten altogether?



Touch for Solution

1 2 3 4 5 6 7 8 9 0

Reset






- 1
- 2
- 3
- 4
- 5
- 6
- 7
- 8

# WELL DONE!

which type of fruit is their favorite. The results are shown in the circle graph to the right. Are there more oranges or kiwi?



oranges

✓  
kiwi

oranges = 3; kiwi = 10



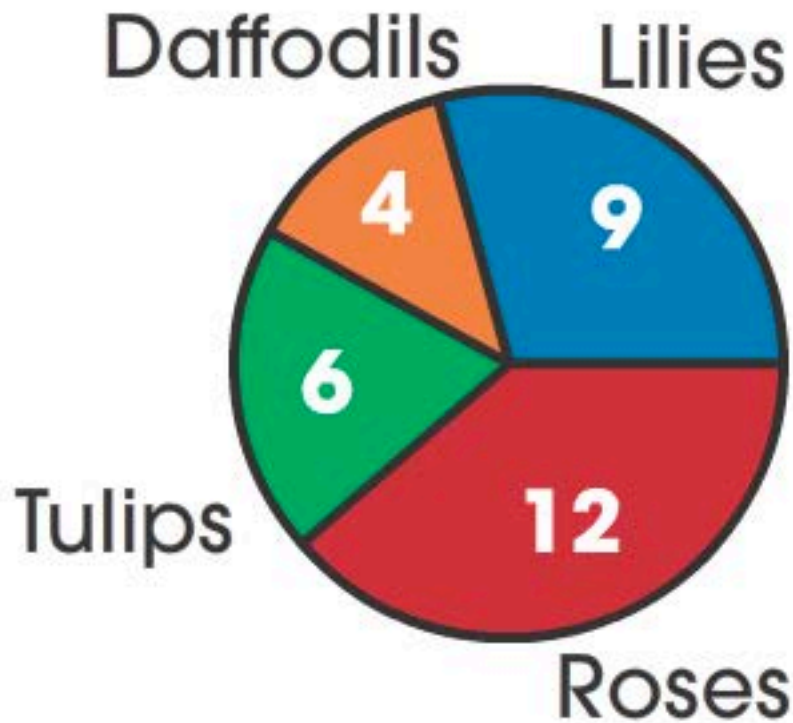
ES

Reset





Look at the following circle graph, then answer the following questions.



Which flower is growing the most?

- roses
- lilies
- tulips



1/6

