ES

1 2 3

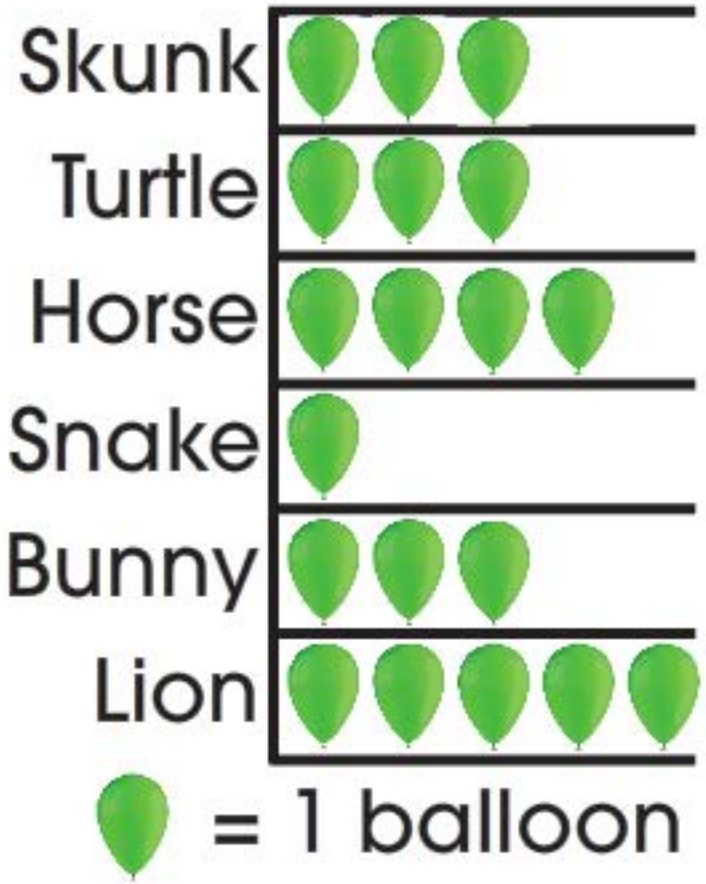

The pictograph below shows how many balloons would be needed to make each animal.

How many balloons were used for the skunk?

1/6

3 balloons

1 2 3 4 5 6 7 8 9 0

Reset

ES

1 2 3

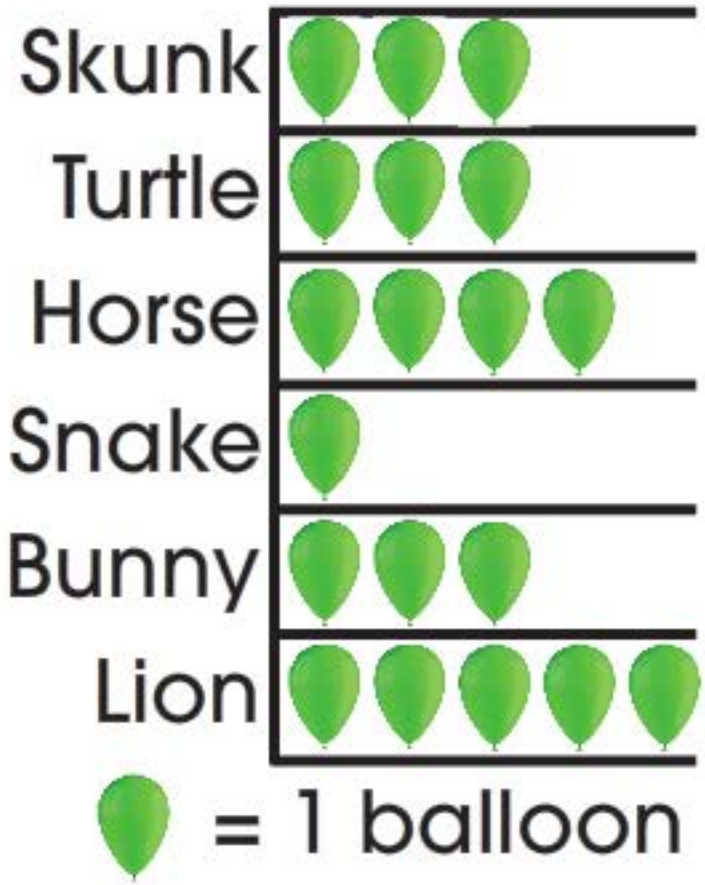

The pictograph below shows how many balloons would be needed to make each animal.

You can make how many snakes with 3 balloons?

3/6

snakes

1 2 3 4 5 6 7 8 9 0

Reset

ES

1 2 3

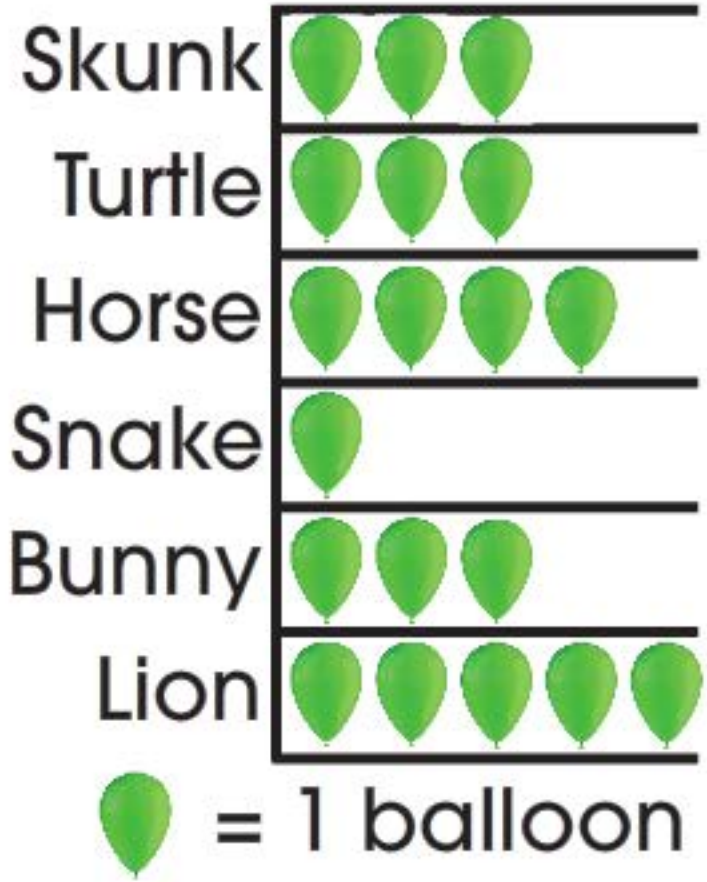

The pictograph below shows how many balloons would be needed to make each animal.

Which animal used the most balloons?

5/6

horse

bunny

lion

Reset