ES

1 2 3

Identify each triangle by its sides.

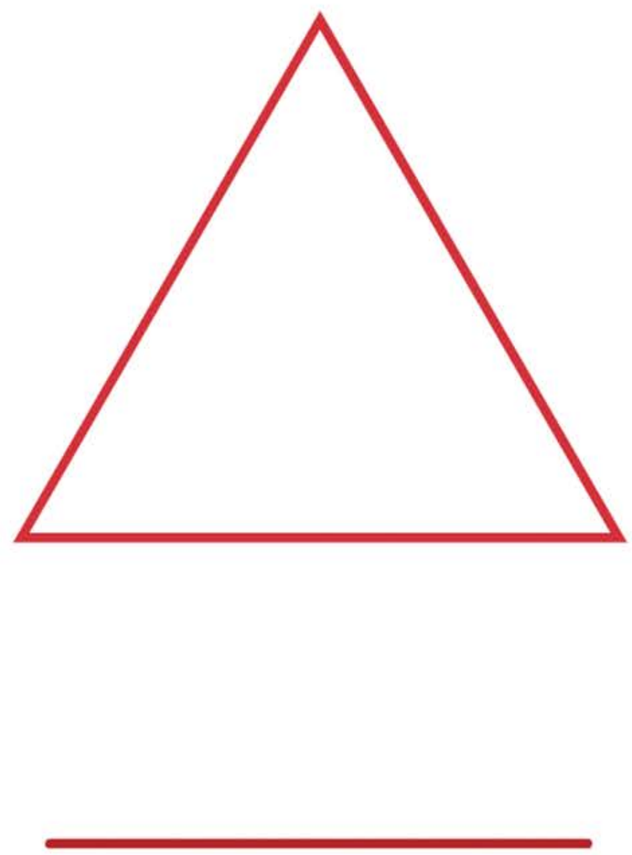

1/10

equilateral isosceles scalene

Reset

ES

1 2 3

Identify each triangle by its sides.

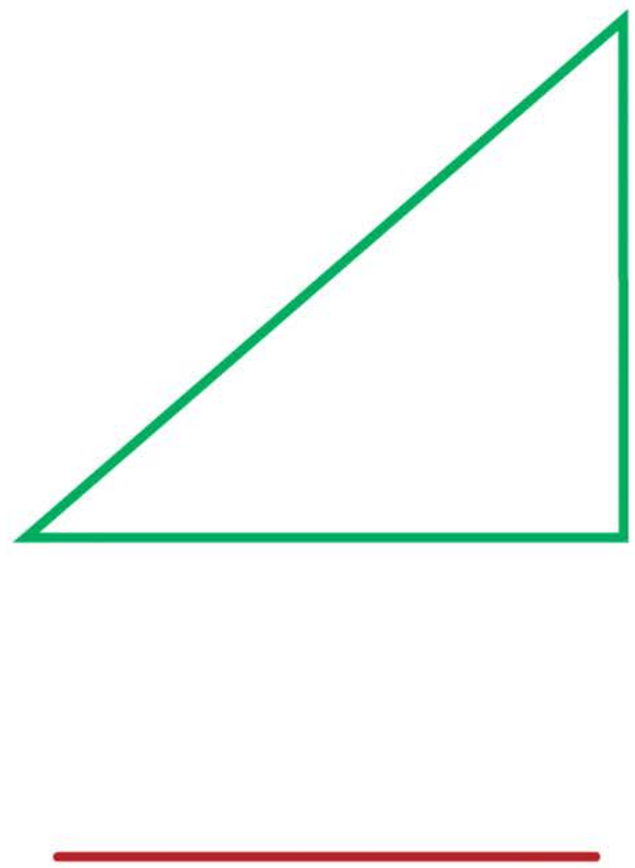

4/10

equilateral isosceles scalene

Reset

ES

Identify each triangle by its sides.

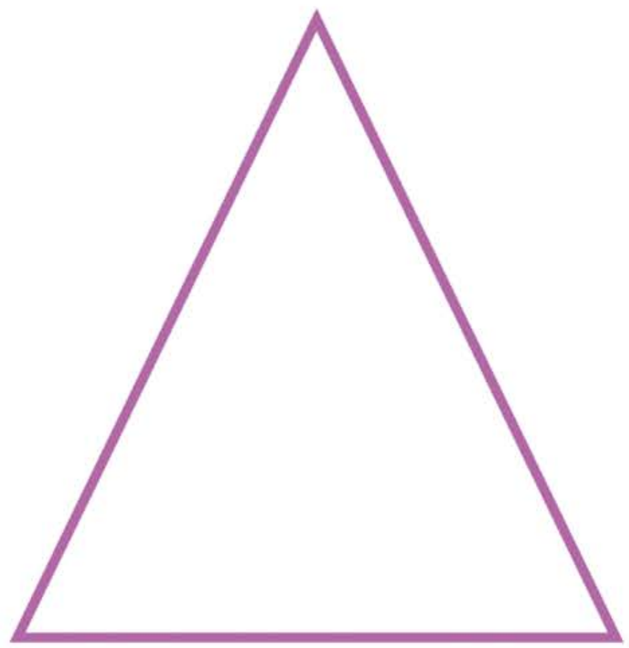

1 2 3

7/10

isosceles

equilateral isosceles scalene

Reset