Touch the symmetrical shapes below.

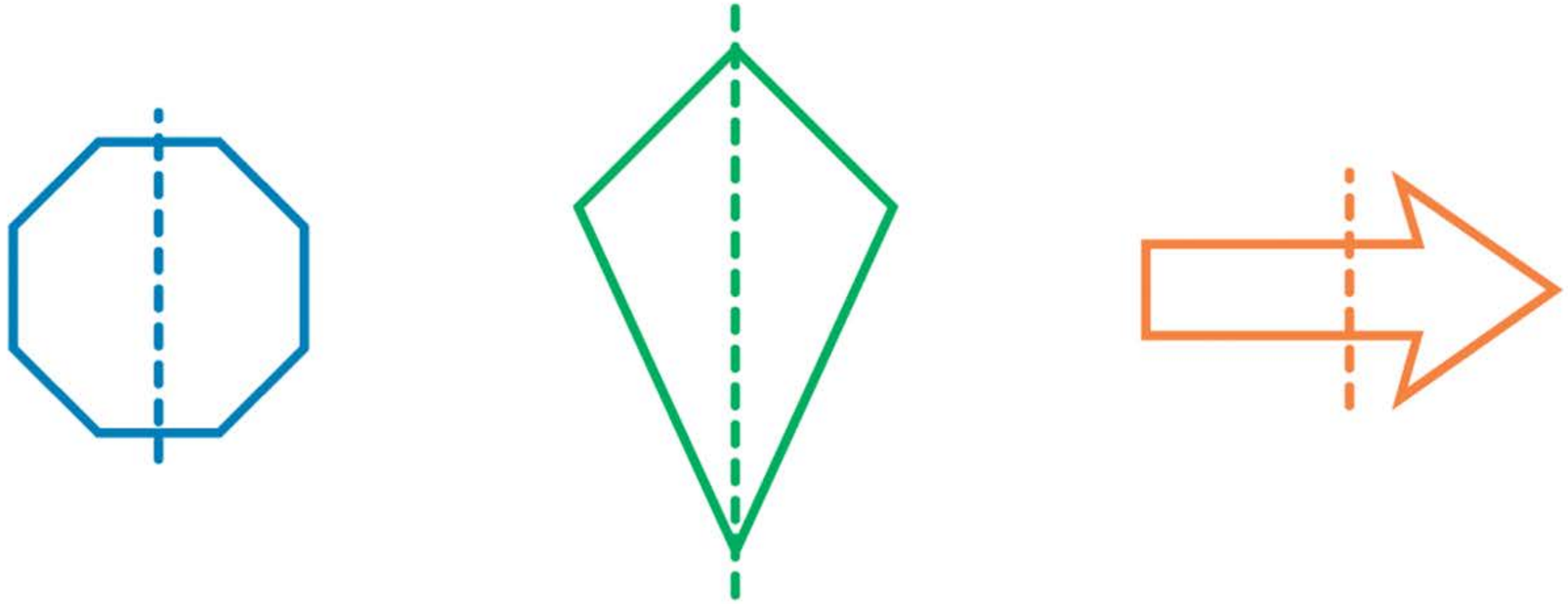

Touch for Solution

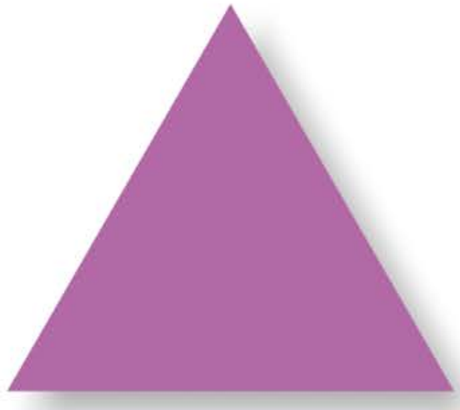

Jayden is asked to draw the congruent shape to the object on the right. Which of the following objects are congruent?

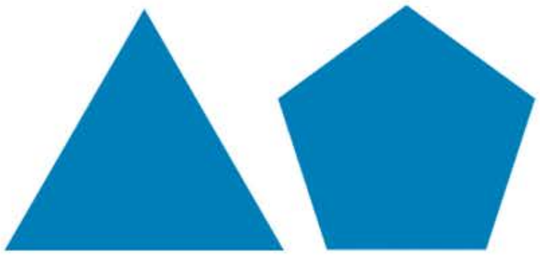

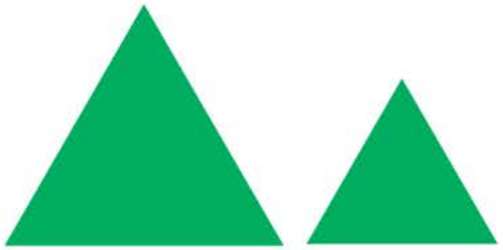

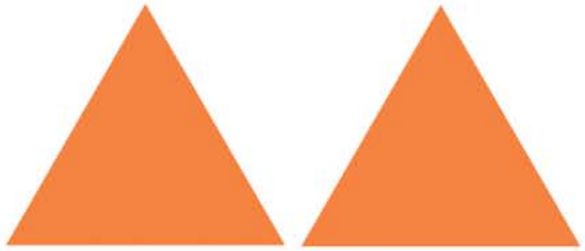

Touch for Solution

ES

1 2 3 4 5 6 7 8

WELL DONE!

shapes below?

a)

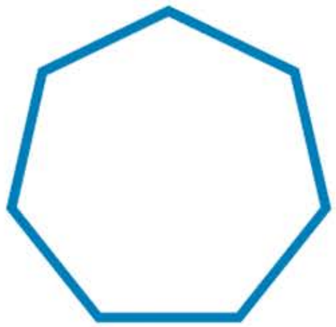

7 order of symmetry

b)

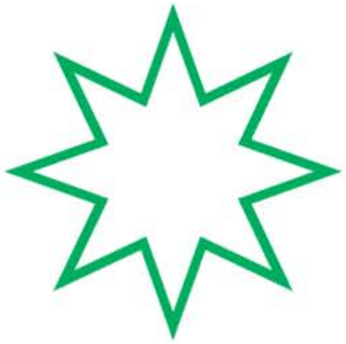

8 order of symmetry

c)

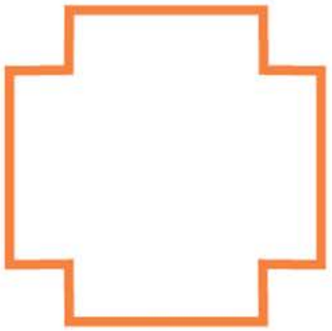

4 order of symmetry

Touch for Solution

1 2 3 4 5 6 7 8 9 0

Reset