ES

1 2 3 4 5 6 7 8

How many sides are used in the following 2-D shapes?

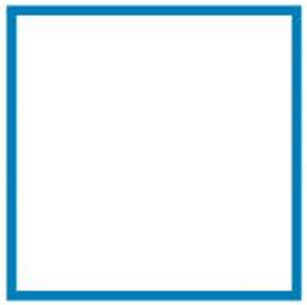

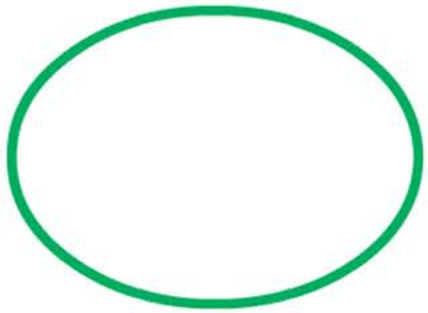

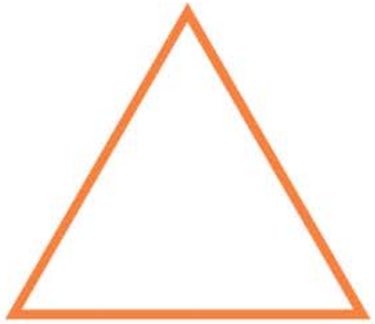

Square

☐ sides

Oval

☐ sides

Triangle

☐ sides

Touch for Solution

1 2 3 4 5 6 7 8 9 0

Reset

How many faces, edges and vertices are used in the following 3-D figure?

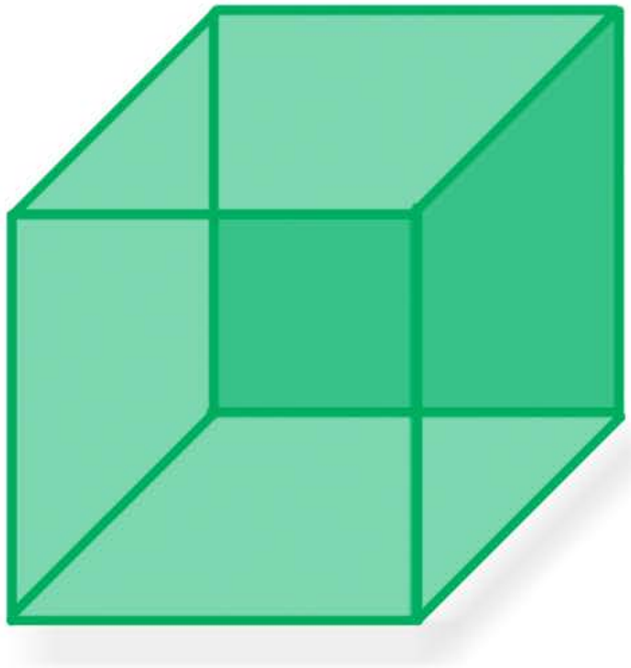

faces

edges

vertices

Touch for Solution

1 2 3 4 5 6 7 8 9 0

WELL DONE!

that this net folds into.

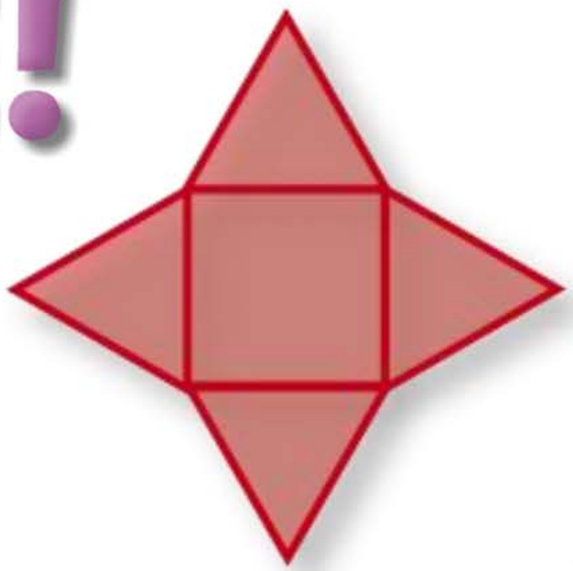

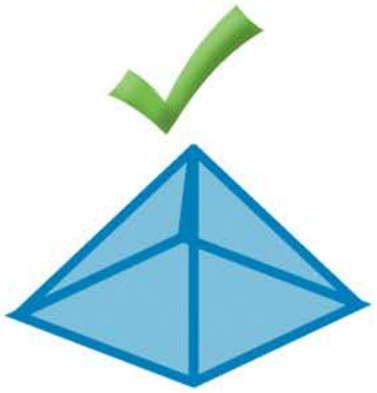

Square Pyramid

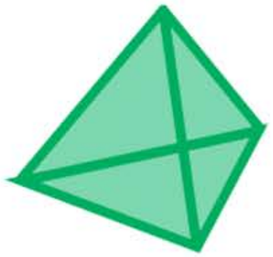

Triangular Pyramid

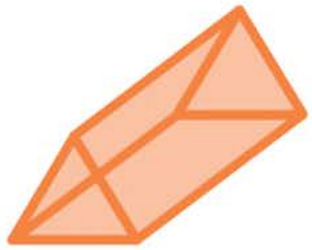

Triangular Prism

Touch for Solution