ES

1 2 3

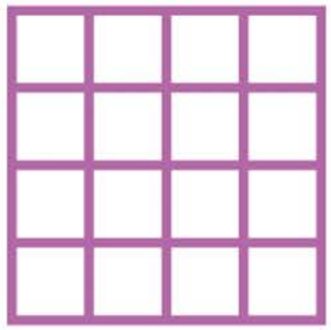

Find the area of the following squares and rectangles.

2/10

area = ☐

square units

1 2 3 4 5 6 7 8 9 0

Reset

ES

1 2 3

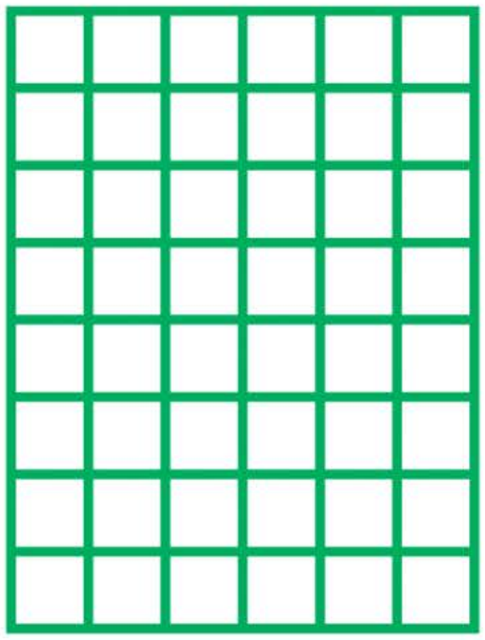

Find the area of the following squares and rectangles.

4/10

area = ☐

square units

1 2 3 4 5 6 7 8 9 0

Reset

ES

1 2 3

Find the area of the following squares and rectangles.

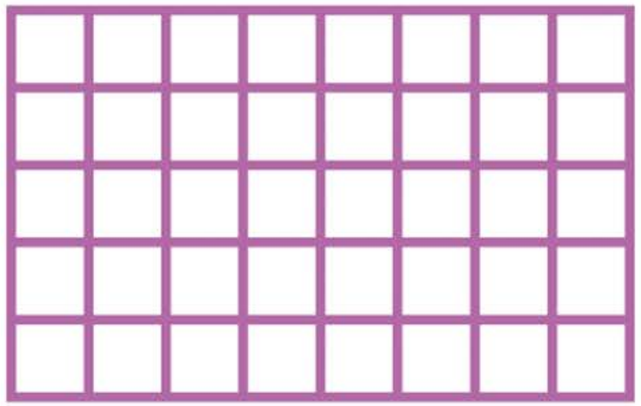

7/10

area = 40
square units

1 2 3 4 5 6 7 8 9 0

Reset