ES

1 2 3

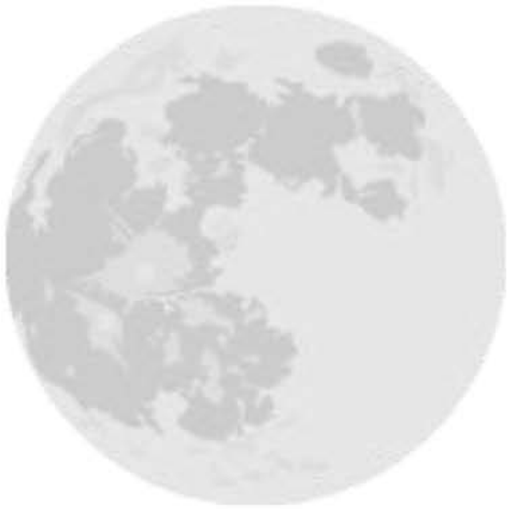

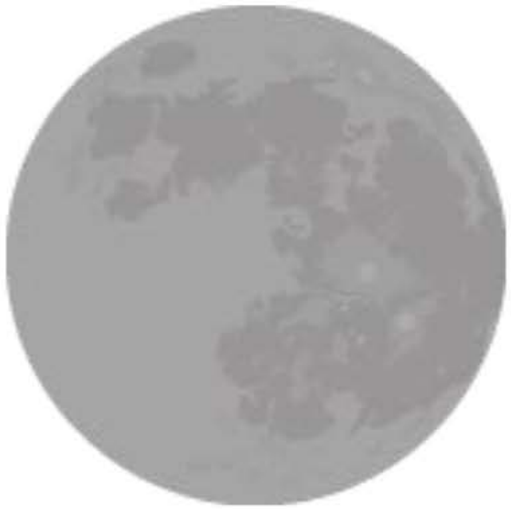

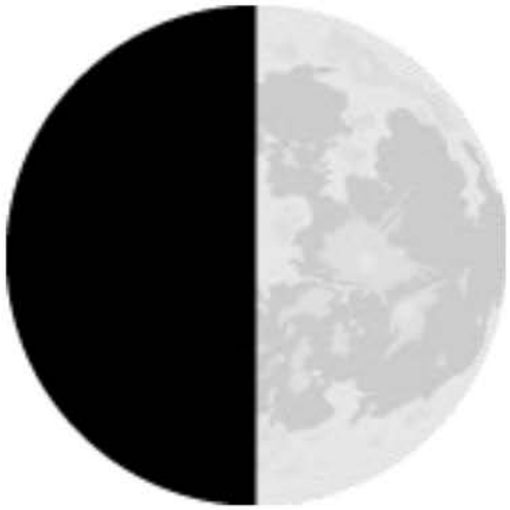

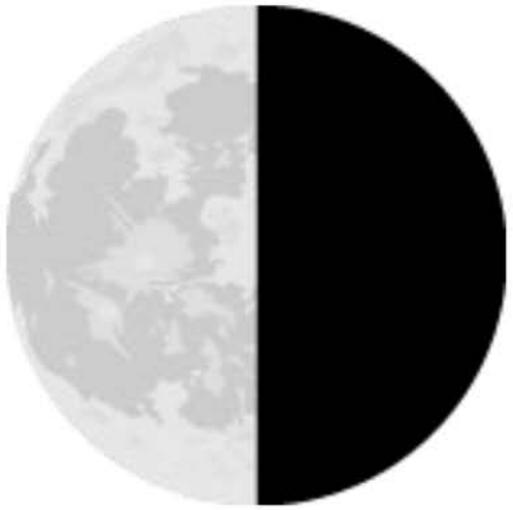

Label the diagrams below by dragging the words from the list.

first quarter moon

last quarter moon

a) full moon

b) new moon

c)

d)

Reset

Moon Phases

AS SEEN FROM SPACE

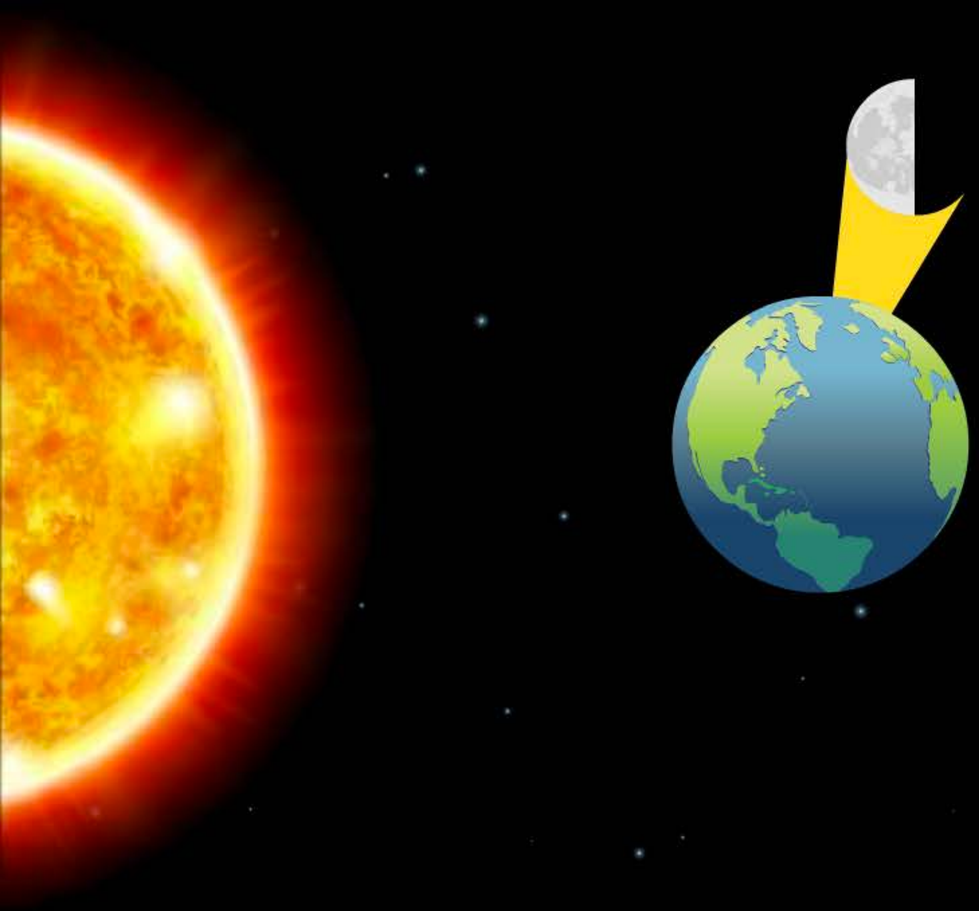

AS SEEN FROM EARTH

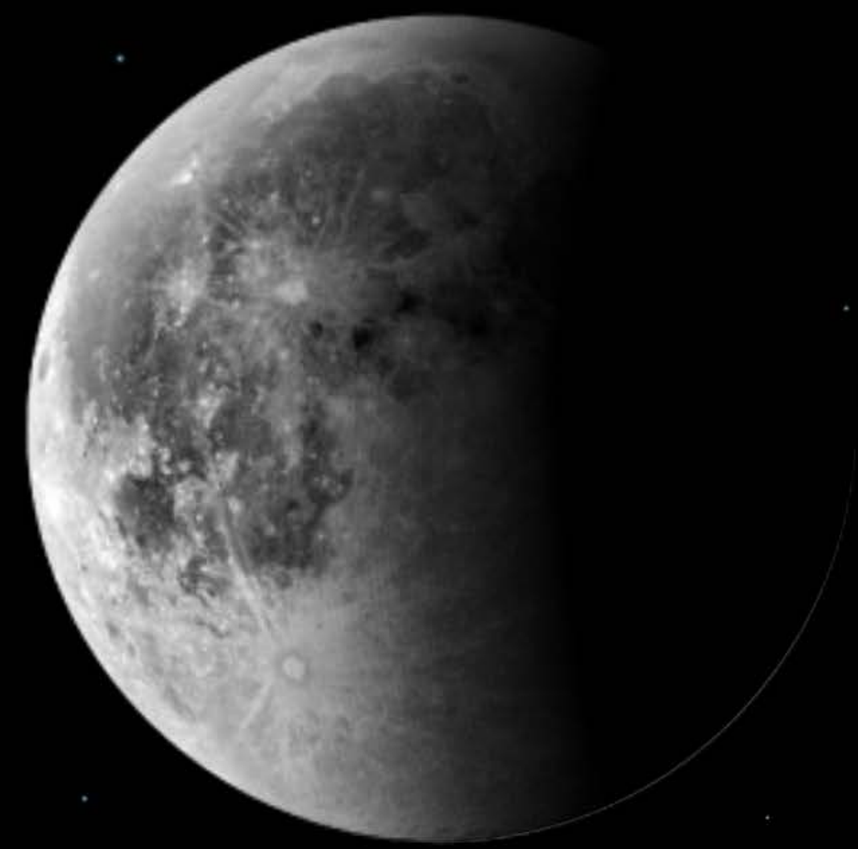

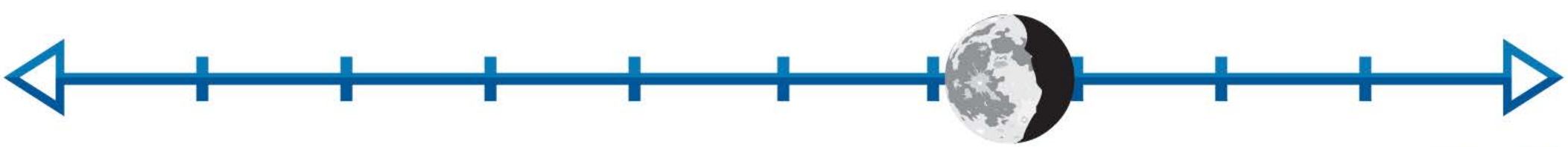

DAY = 20

WANING HALF

ES ? Reset

ES

1 2 3 4 5

Number the six phases of the moon from 1 to 6 in order they occur in the lunar cycle.

1 2 6

5	a) Last Quarter
3	b) Waxing Gibbous
4	c) Full Moon
	d) New Moon
	e) First Quarter
	f) Waning Crescent

Reset